Even Numbers

1.

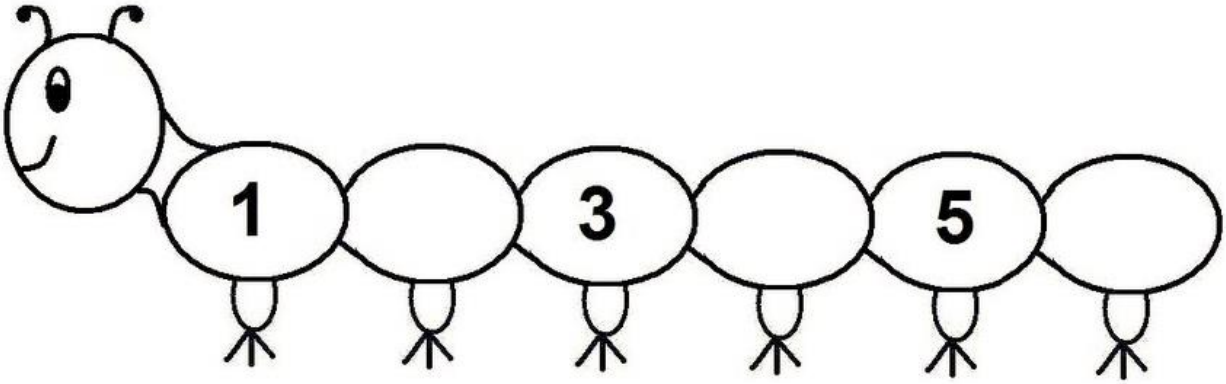

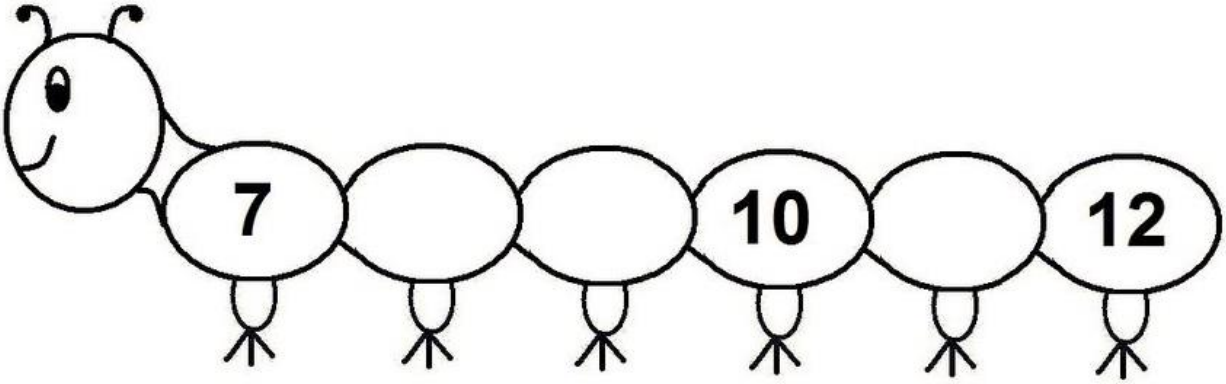

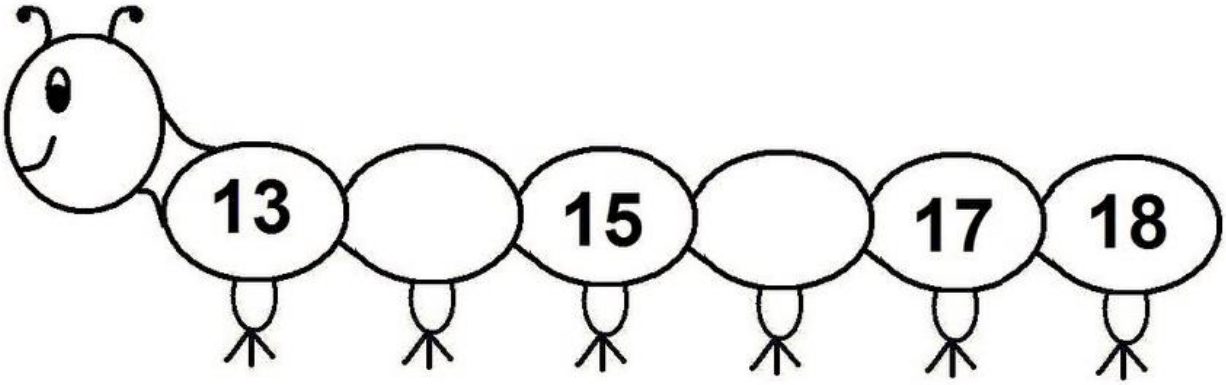

Write the missing numbers on the caterpillars:

Even Numbers

2. Count and write how many.

1.

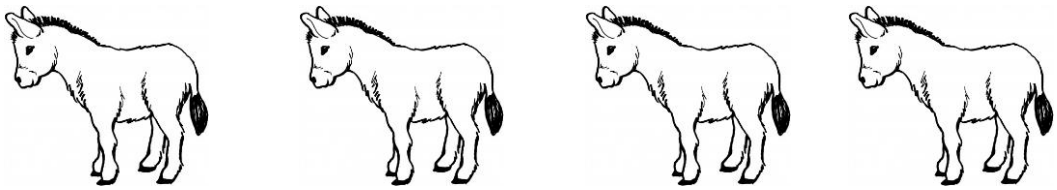

There are _____ donkeys.

2.

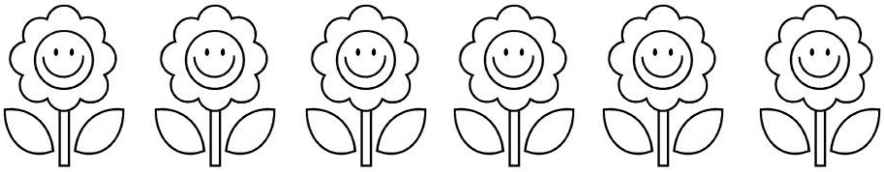

There are _____ flowers.

3.

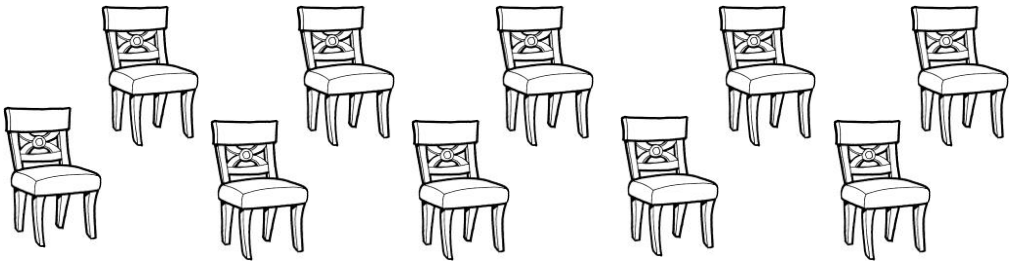

There are _____ chairs.

4.

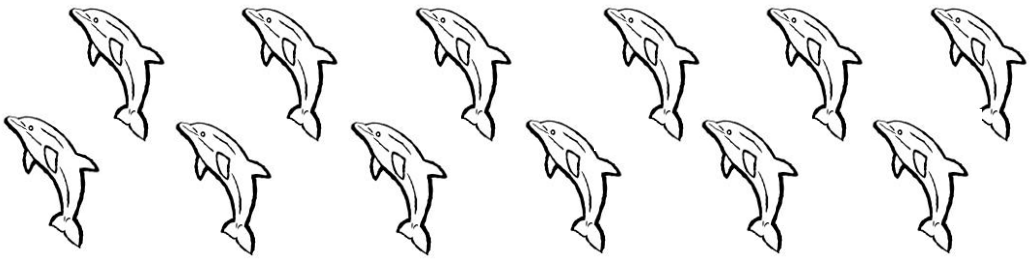

There are _____ dolphins.